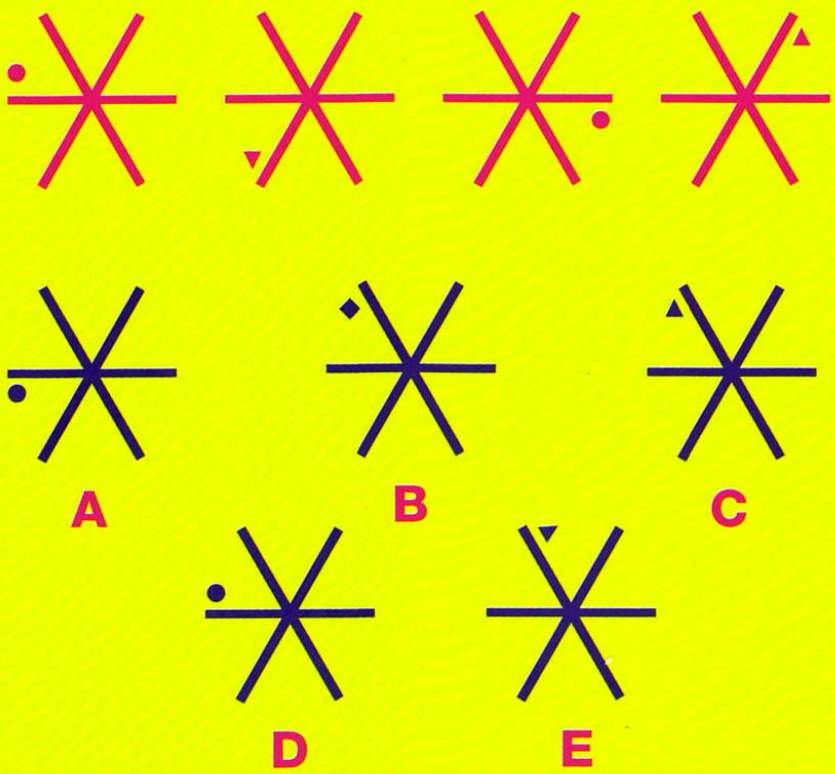

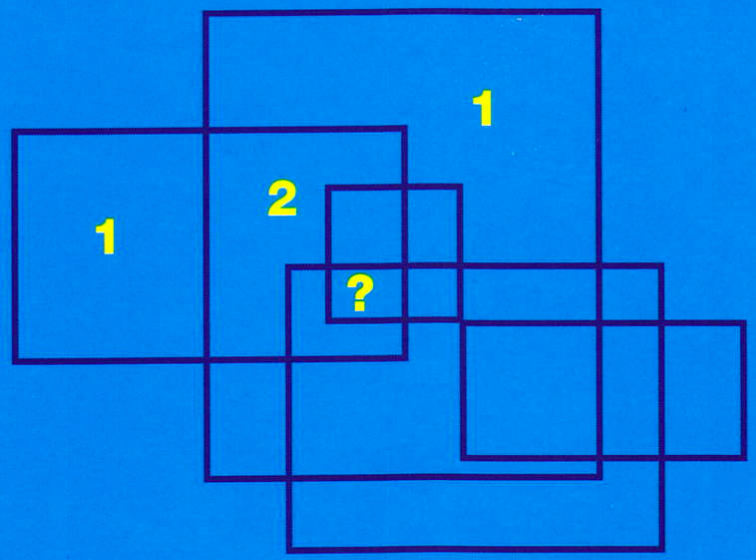

Which of the following comes next in the sequence?

This figure has been partially filled with numbers according to a system. Can you work out the logic of the system and replace the question mark with a number?